Teens with Ten-Frames

Count. Write the number.

NOTE Students use double ten-frames to represent teen numbers.

1. 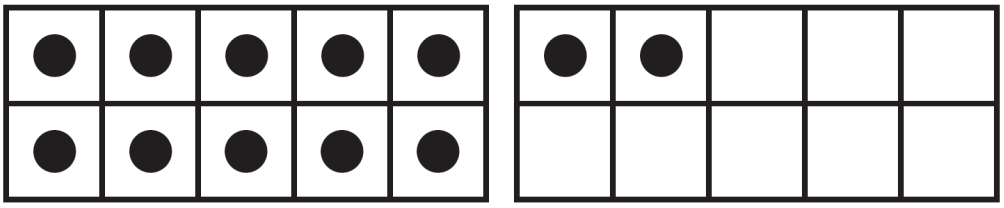 _____

2. 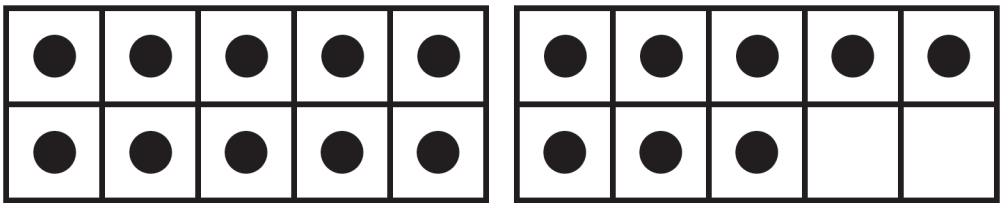 _____

Fill in the empty ten-frame.

3. 14 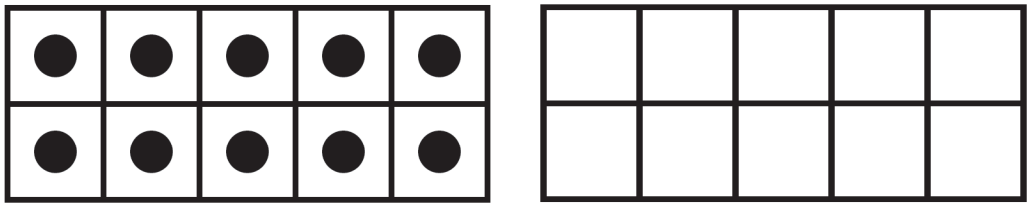

4. 16 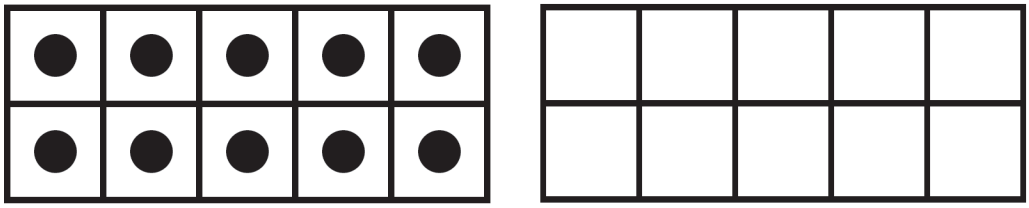

© Pearson Education, Inc., or its affiliates. All Rights Reserved. K